Minus rechnen bis 100

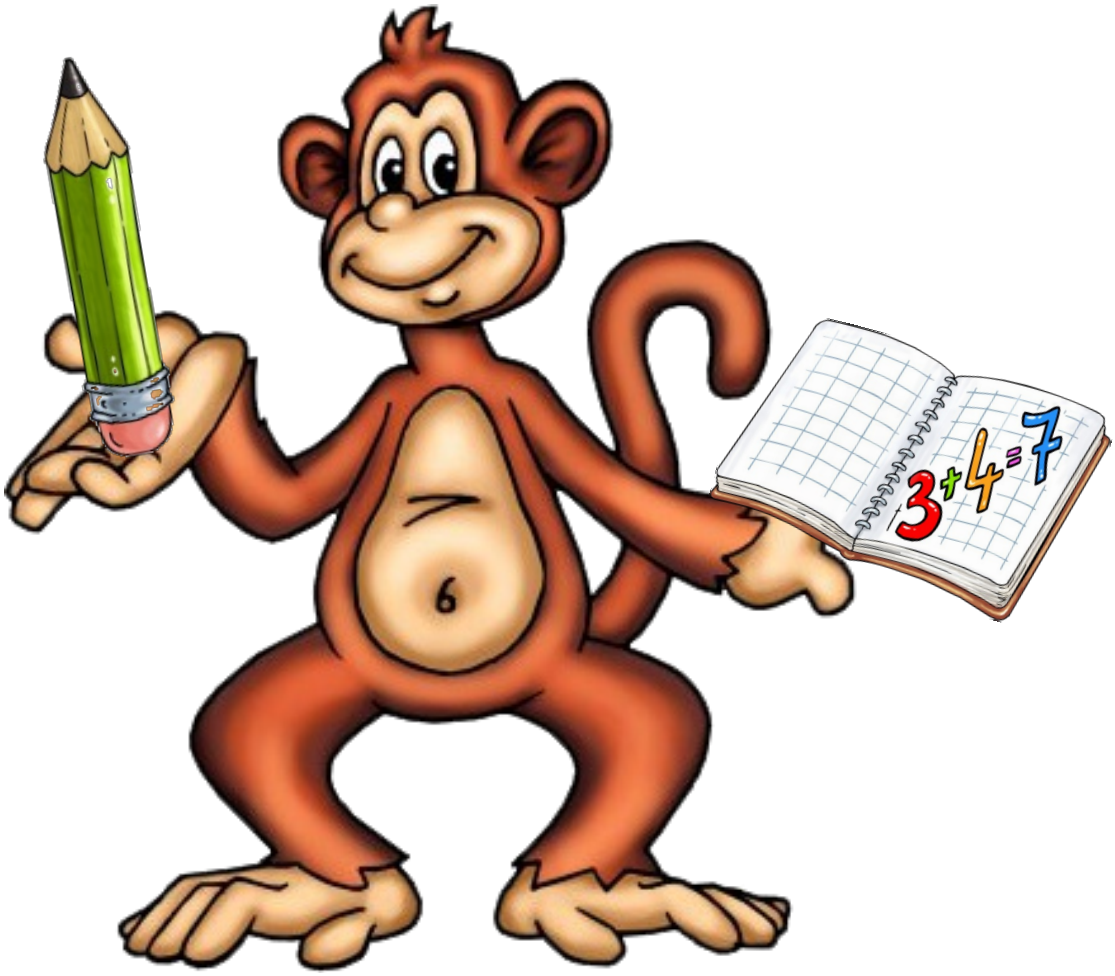

Dieses Heft gehört

_____

Zahlenraum bis 100

Subtrahiere Z - Z

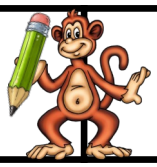

1

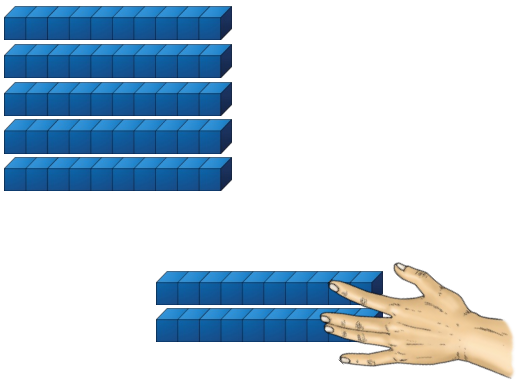

70 - 20 = _____

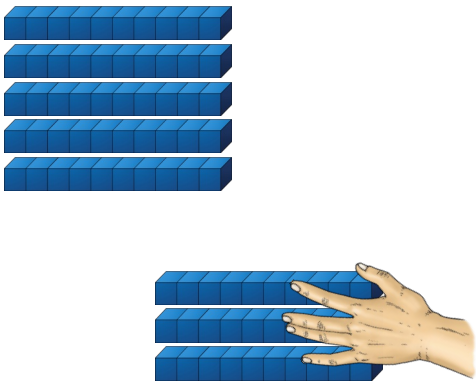

80 - 30 = _____

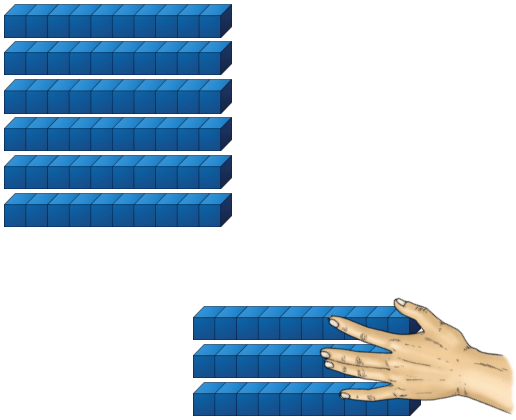

90 - _____ = _____

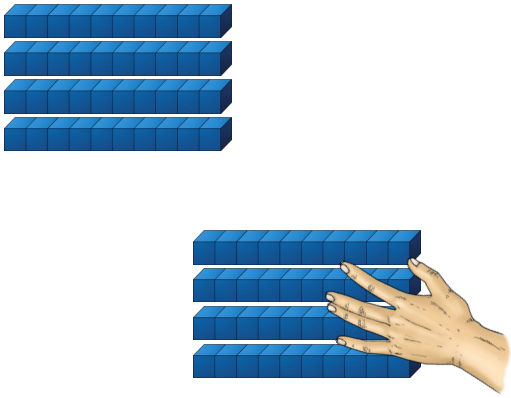

80 - _____ = _____

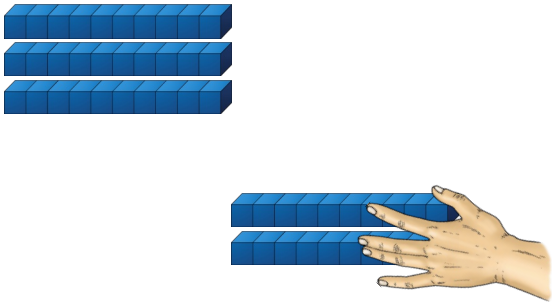

50 - _____ = _____

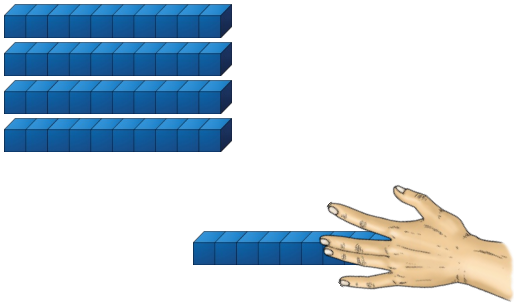

50 - _____ = _____

Zahlenraum bis 100

Subtrahiere Z - Z

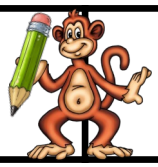

2

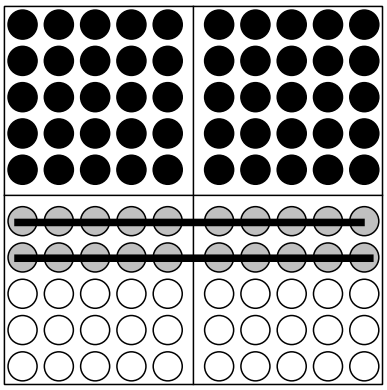

70 - 20 = _____

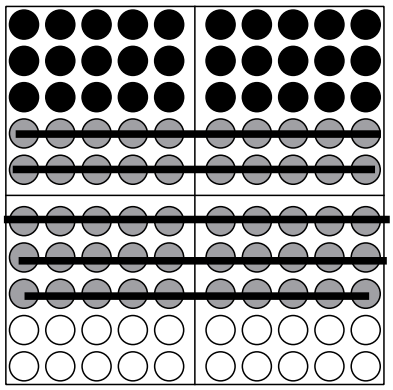

80 - 50 = _____

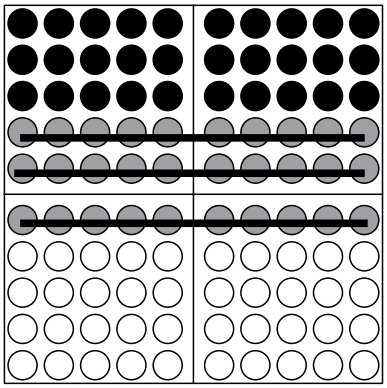

60 - _____ = _____

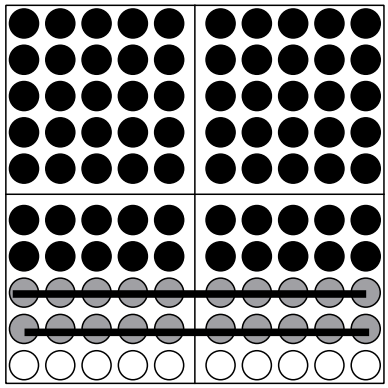

90 - _____ = _____

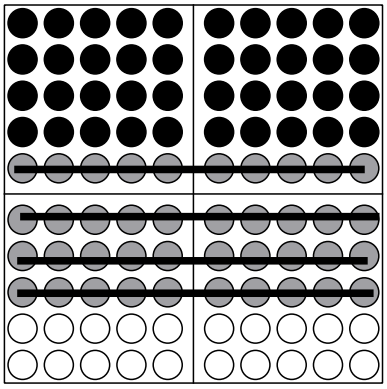

80 - _____ = _____

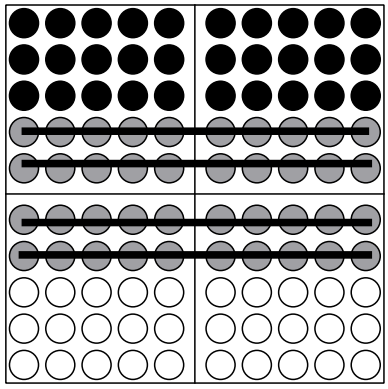

70 - _____ = _____

Zahlenraum bis 100

Subtrahiere Z - Z

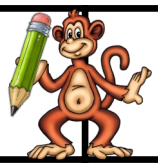

3

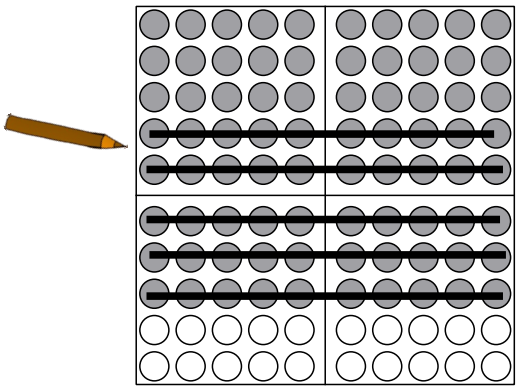

80 - 50 = _____

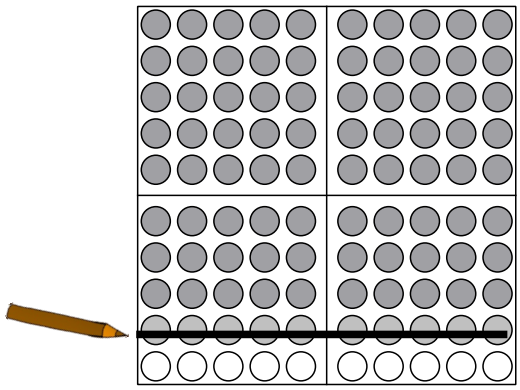

90 - 40 = _____

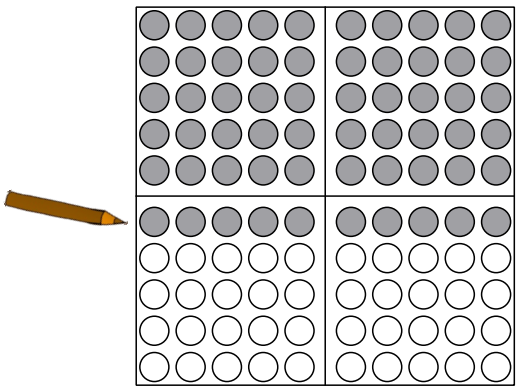

60 - 30 = _____

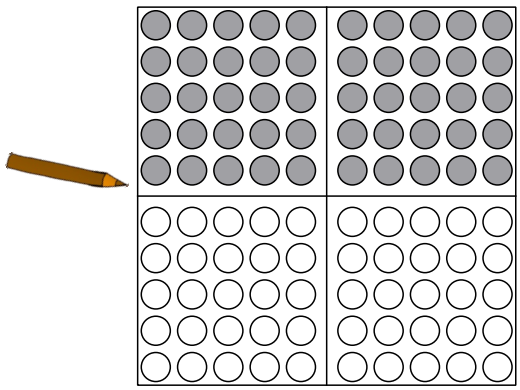

50 - 10 = _____

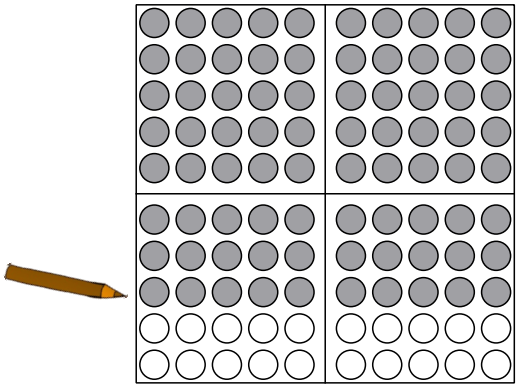

80 - 30 = _____

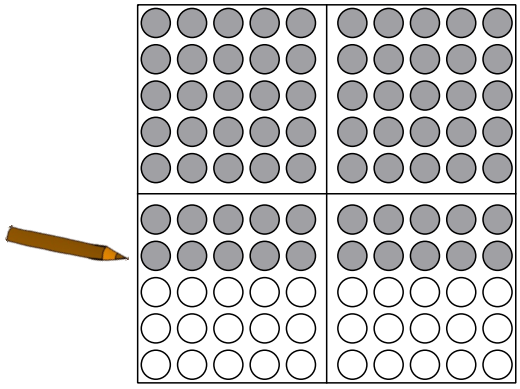

70 - 40 = _____

Zahlenraum bis 100

Subtrahiere ZE - E

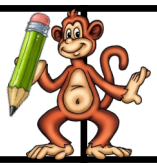

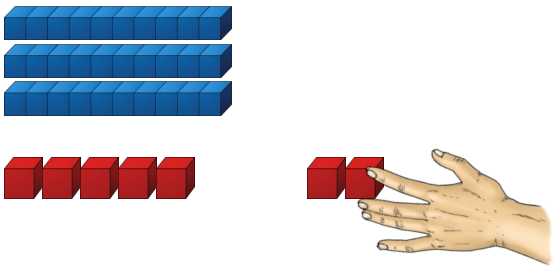

37 - 2 = _____

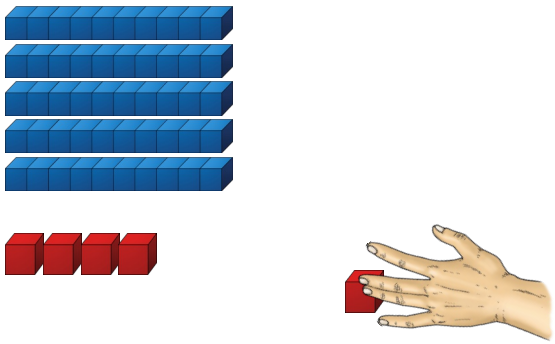

55 - 1 = _____

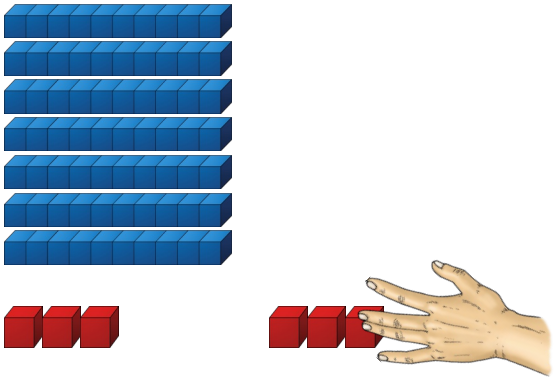

76 - _____ = _____

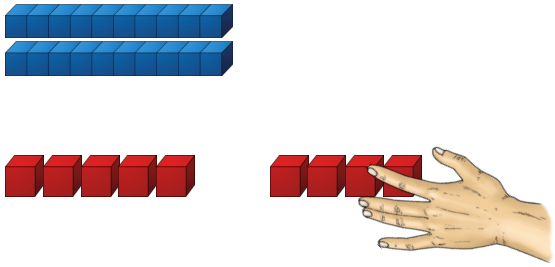

29 - _____ = _____

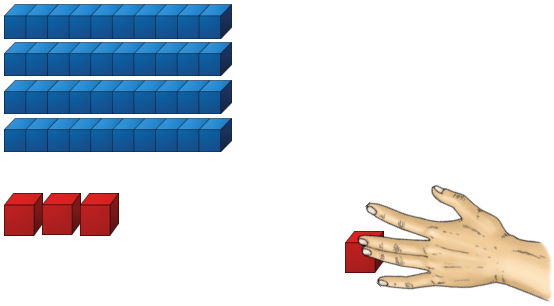

44 - _____ = _____

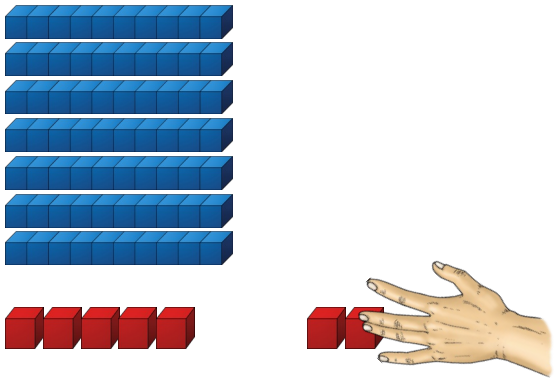

77 - 2 = _____

Zahlenraum bis 100

Subtrahiere ZE - E

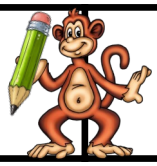

5

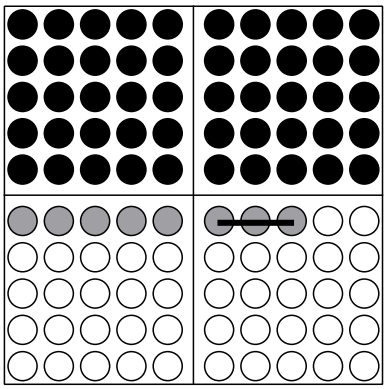

58 - 3 = _____

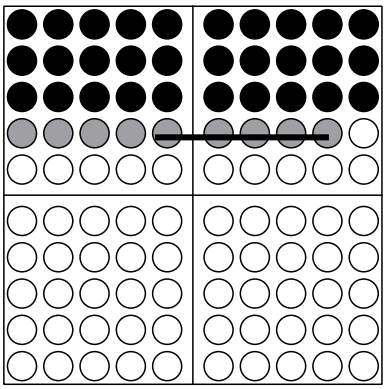

39 - 5 = _____

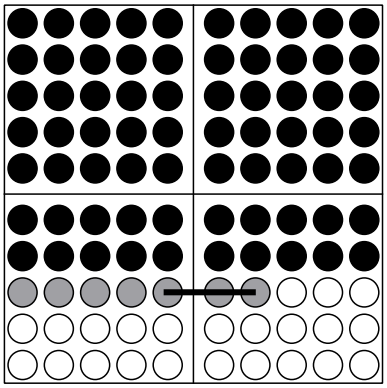

77 - 3 = _____

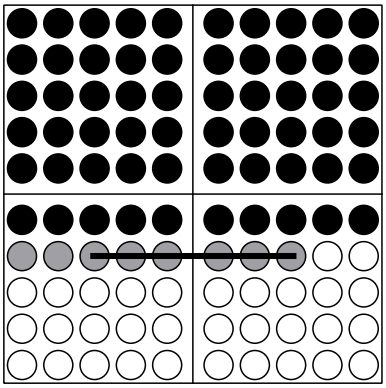

68 - 6 = _____

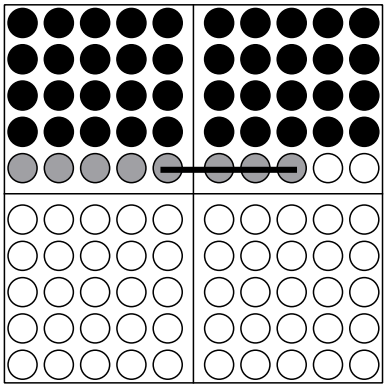

48 - 4 = _____

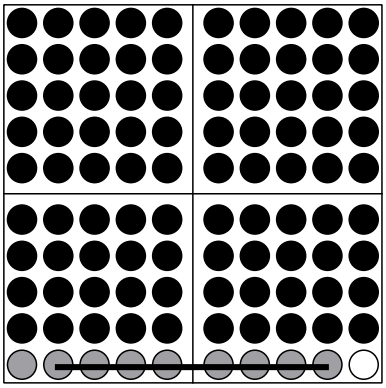

99 - 8 = _____

Zahlenraum bis 100

Subtrahiere ZE - E

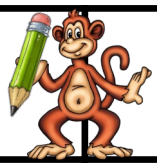

6

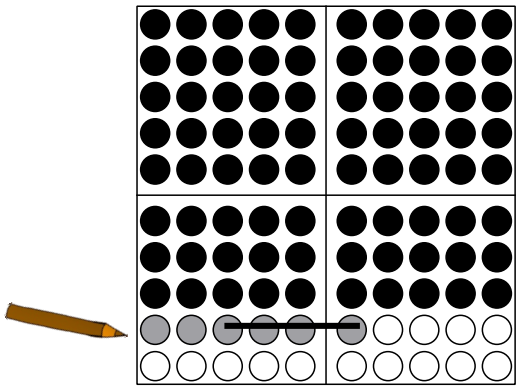

86 - 4 = _____

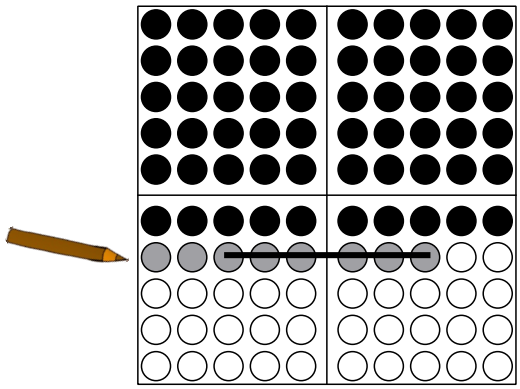

68 - 6 = _____

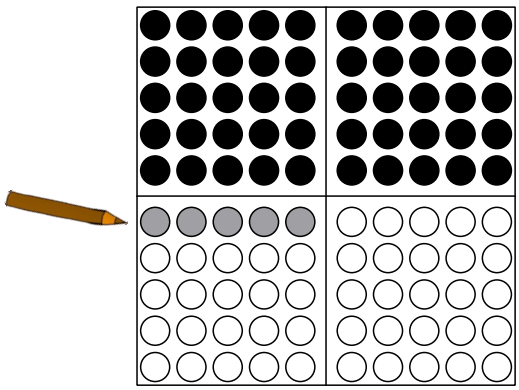

55 - 4 = _____

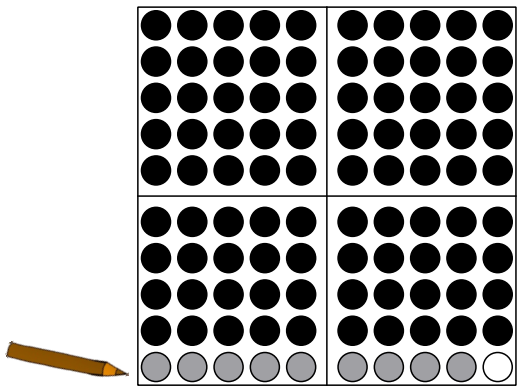

99 - 7 = _____

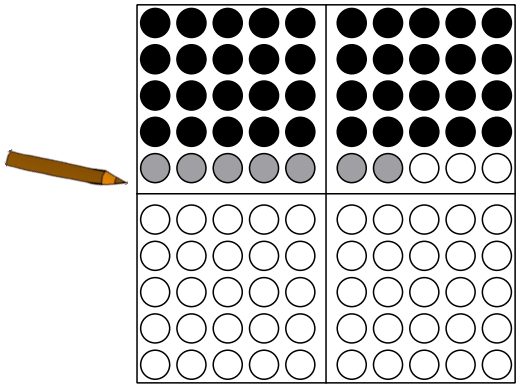

47 - 3 = _____

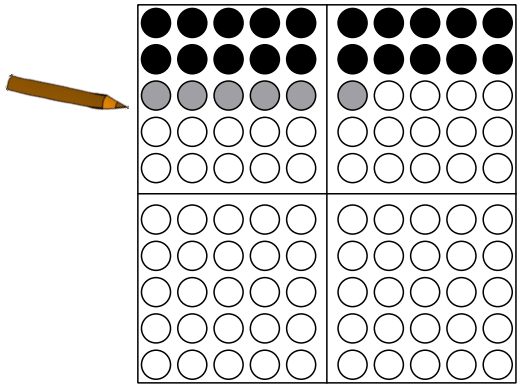

26 - 2 = _____

Zahlenraum bis 100

Subtrahiere ZE- Z

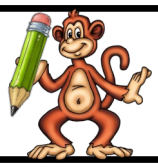

7

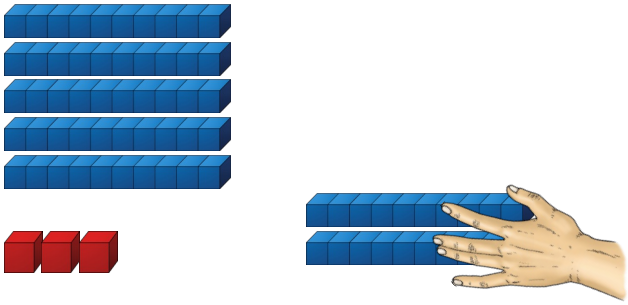

73 - 20 = _____

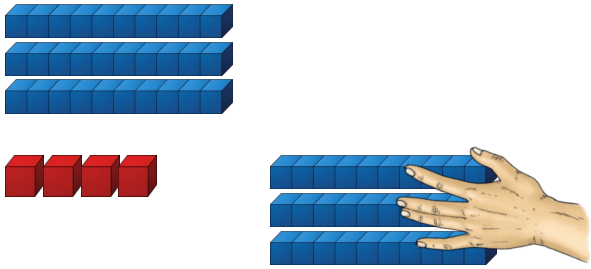

64 - 30 = _____

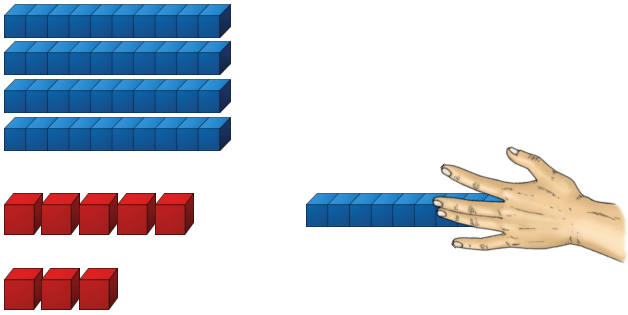

58 - _____ = _____

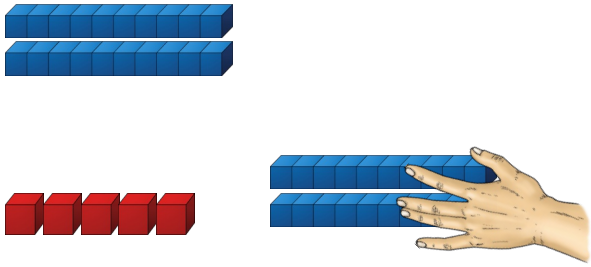

45 - _____ = _____

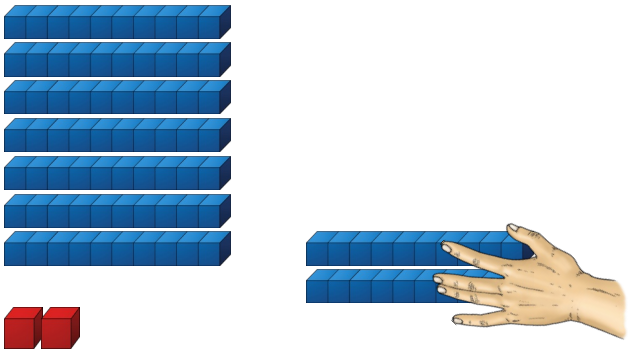

92 - _____ = _____

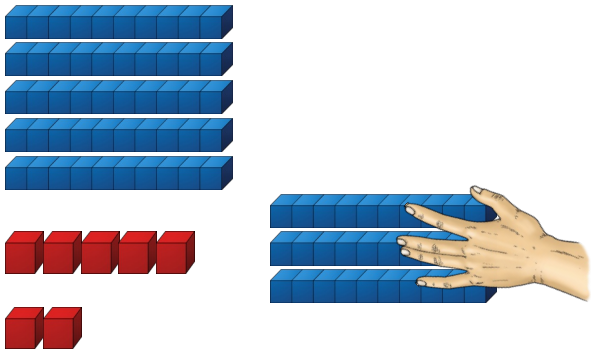

87 - _____ = _____

Zahlenraum bis 100

Subtrahiere ZE - ZE

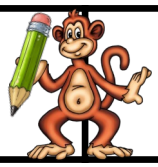

8

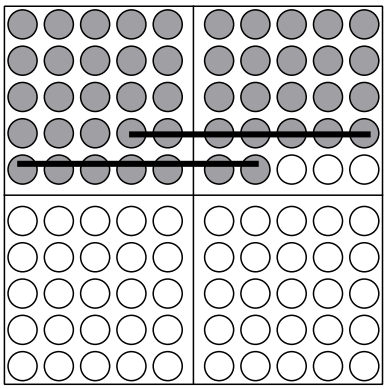

47 - 14 = _____

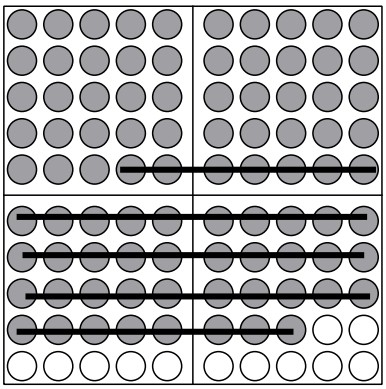

88 - 45 = _____

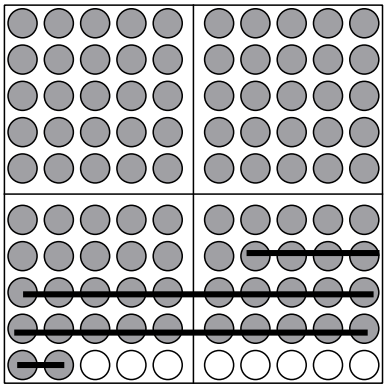

92 - 26 = _____

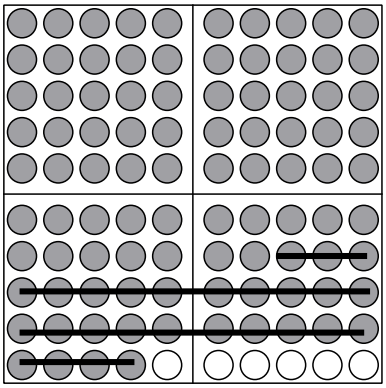

94 - 27 = _____

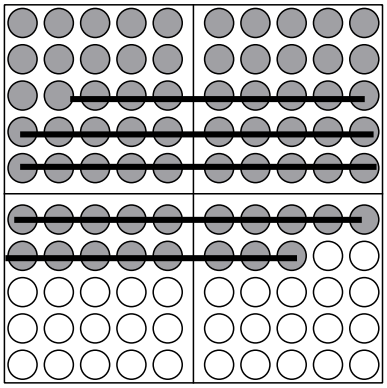

68 - 46 = _____

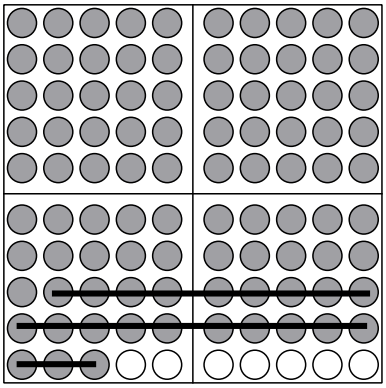

93 - 22 = _____

Zahlenraum bis 100

Subtrahiere ZE - ZE

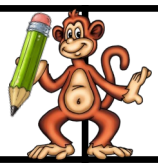

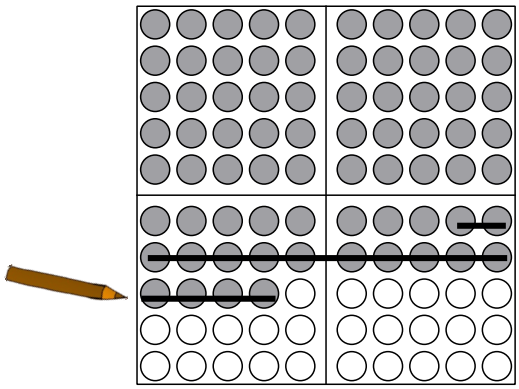

74 - 16 = _____

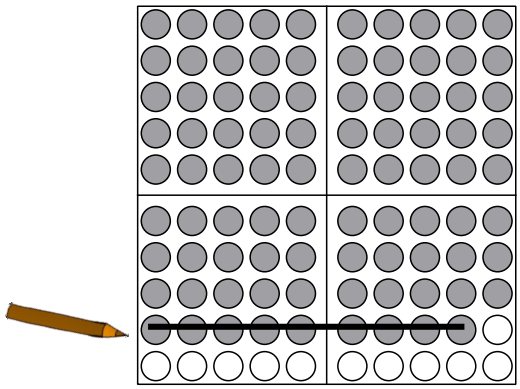

89 - 23 = _____

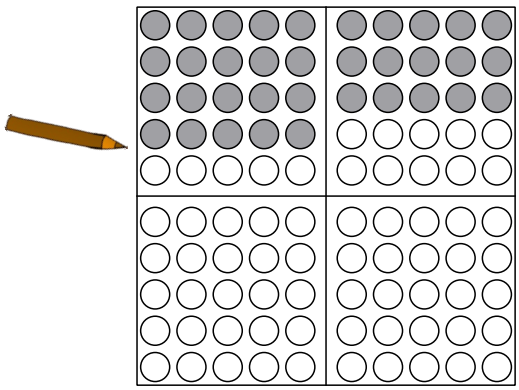

35 - 12 = _____

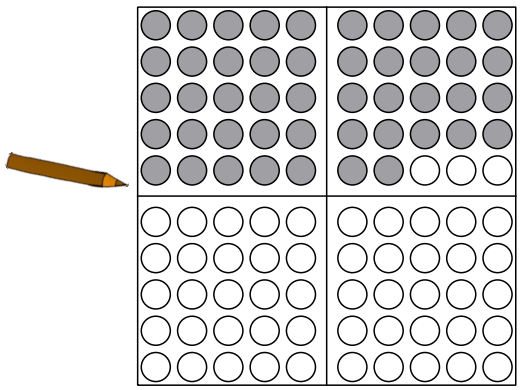

47 - 25 = _____

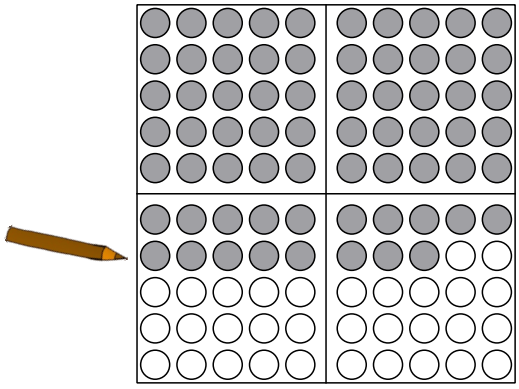

68 - 14 = _____

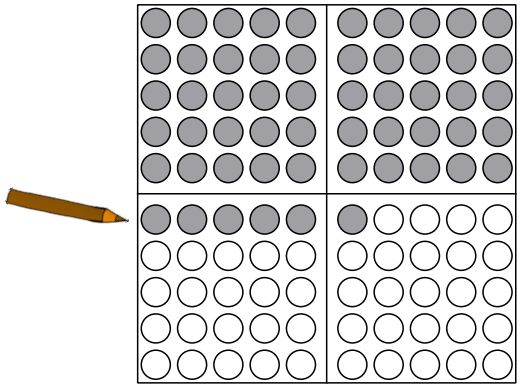

56 - 22 = _____